Math Practice

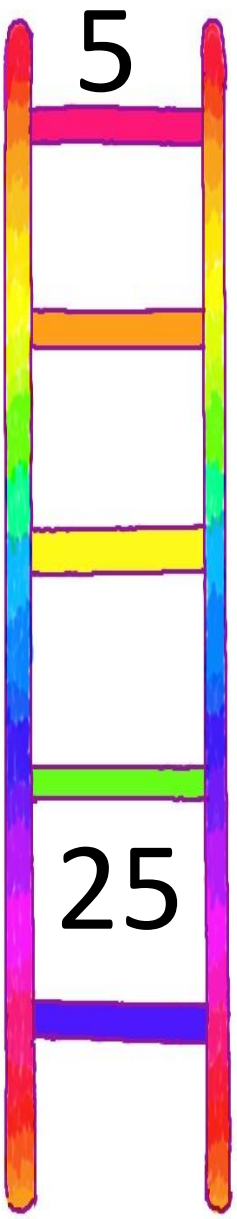

Skip count by 5s

What are the missing numbers?

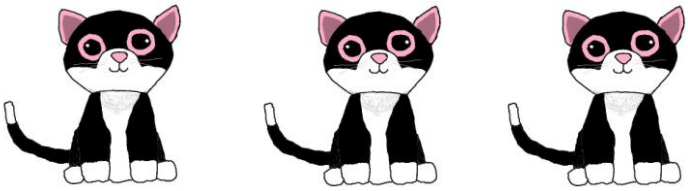

3		5

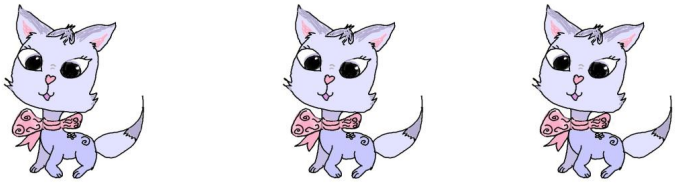

7		5

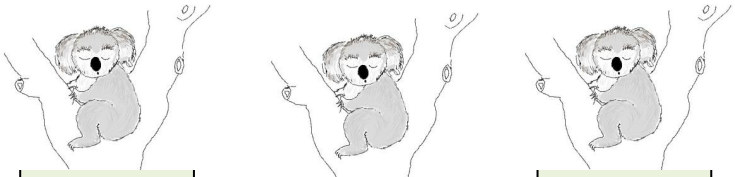

10		12

5		7		9		11	

13	12		10			7

Made by Liest at the Homeschool Den

Math Practice

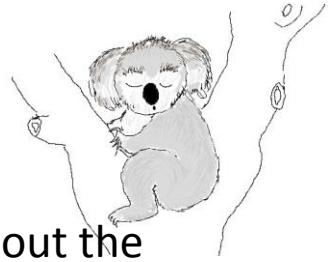

Skip count by 10s

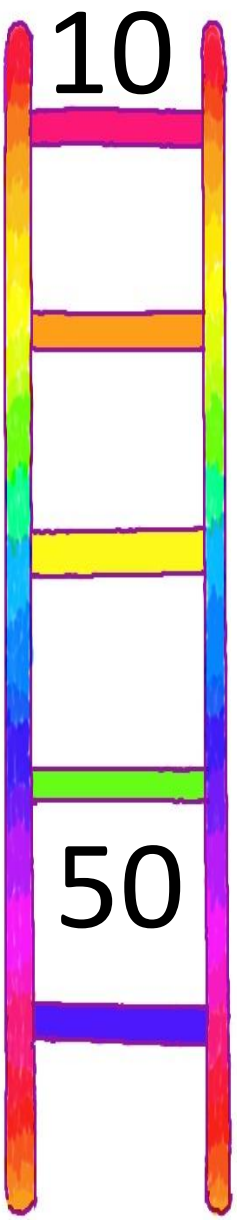

Use counters to figure out the missing number.

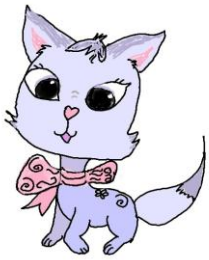

3 + 5 = ☐

4 + 2 = ☐

3 + 4 = ☐

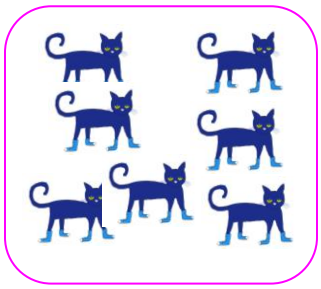

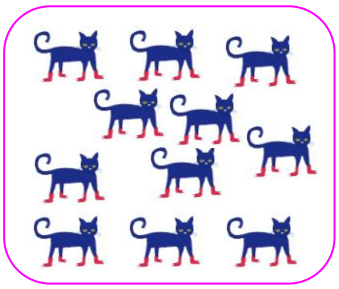

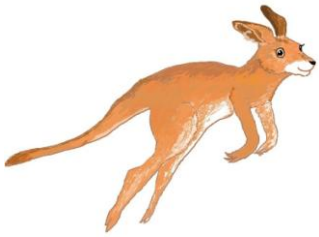

Count how many are in each set.
Which has more?

_____ _____

Math Practice

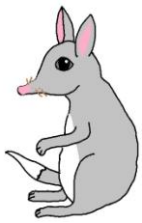

What comes after...

7 _____

2 _____

14 _____

2 _____

40 _____

3 _____

13 _____

What comes before...

2 _____

7 _____

10 _____

12 _____

8 _____

5 _____

9 _____

Made by Liest at the Homeschool Den